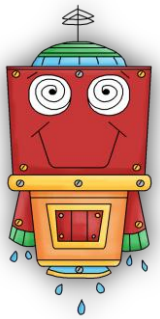

Name: _____

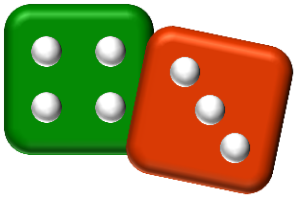

Roll each number cube once. The numbers on the cubes tell you which number to use and what task to do.

Number	Task
❶ 12	❶ Odd or even?
❷ 15	❷ Show with ten-frames
❸ 14	❸ Show using coins
❹ 18	❹ How many more to make 20?
❺ 11	❺ Count on the next 5 numbers by 10s
❻ 13	❻ Make the number using three different equations

Clip art by Dollar Doodles, http://www.dollardoodles.com/

©2012 Donna Boucher

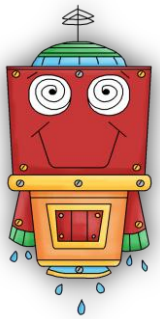

Name: _____

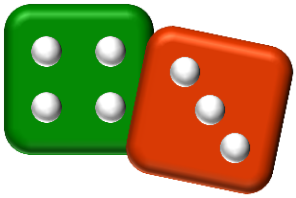

Roll each number cube once. The numbers on the cubes tell you which number to use and what task to do.

NUMBER	TASK
1	1 Odd or even?
2	2 Show with ten-frames
3	3 Show using coins
4	4 How many more to make _____?
5	5 Count on the next 5 numbers by 10s
6	6 Make the number using three different equations

Clip art by Dollar Doodles, http://www.dollardoodles.com/

©2012 Donna Boucher

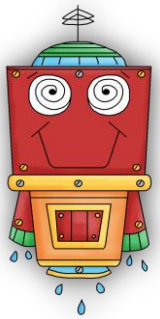

Name: _____

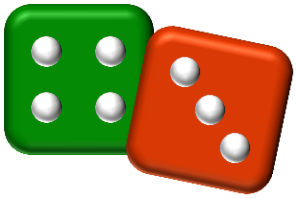

Roll each number cube once. The numbers on the cubes tell you which number to use and what task to do.

Number	Task
1	1
2	2
3	3
4	4
5	5
6	6

Clip art by Dollar Doodles, http://www.dollardoodles.com/

©2012 Donna Boucher